




How many can you count?








How many objects can you count?



How many objects can you count?



How many objects can you count?

