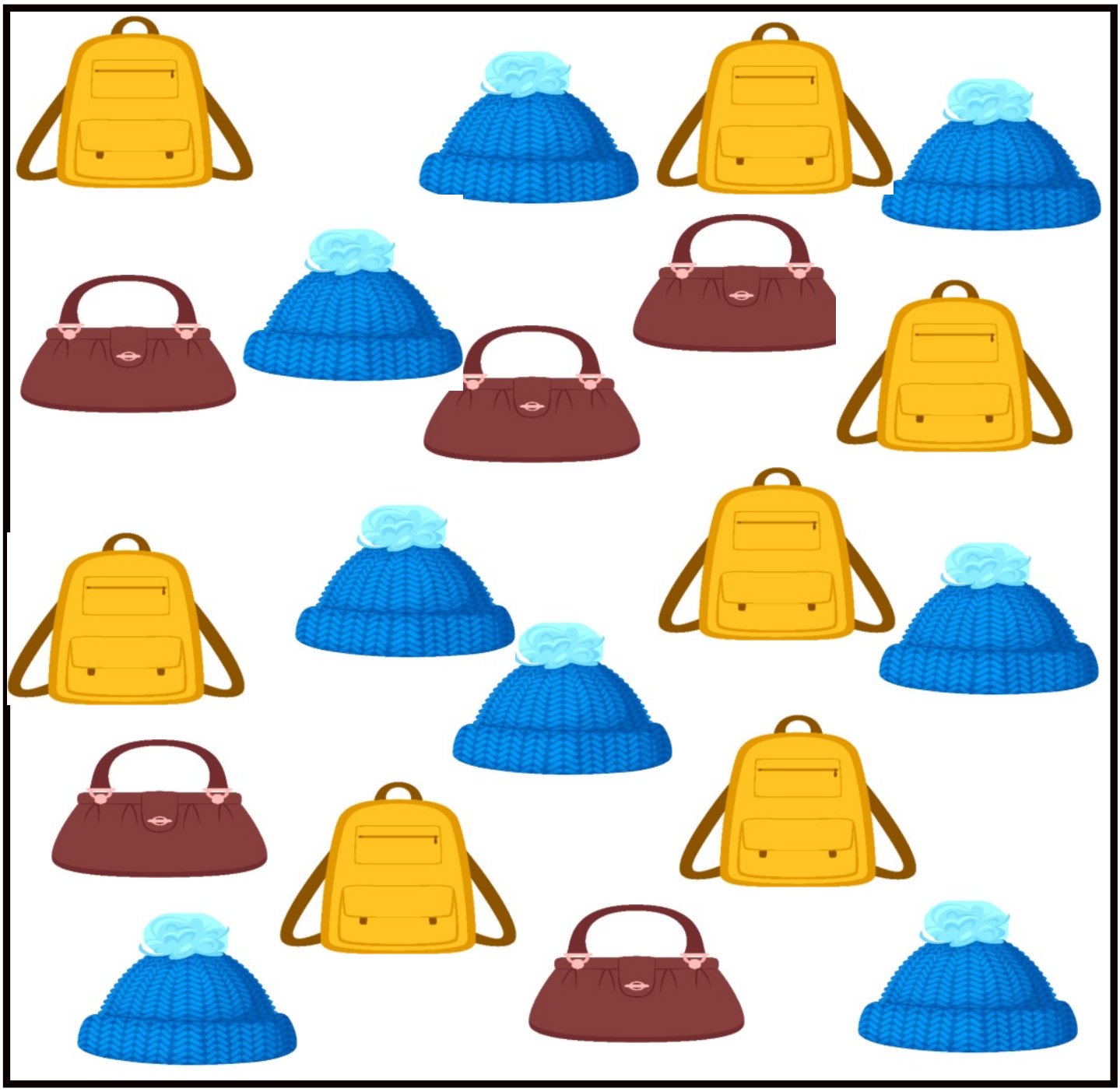

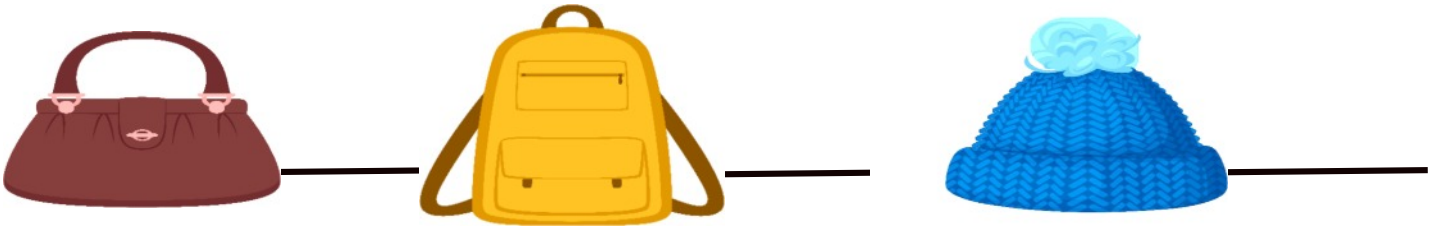

How many can you count?

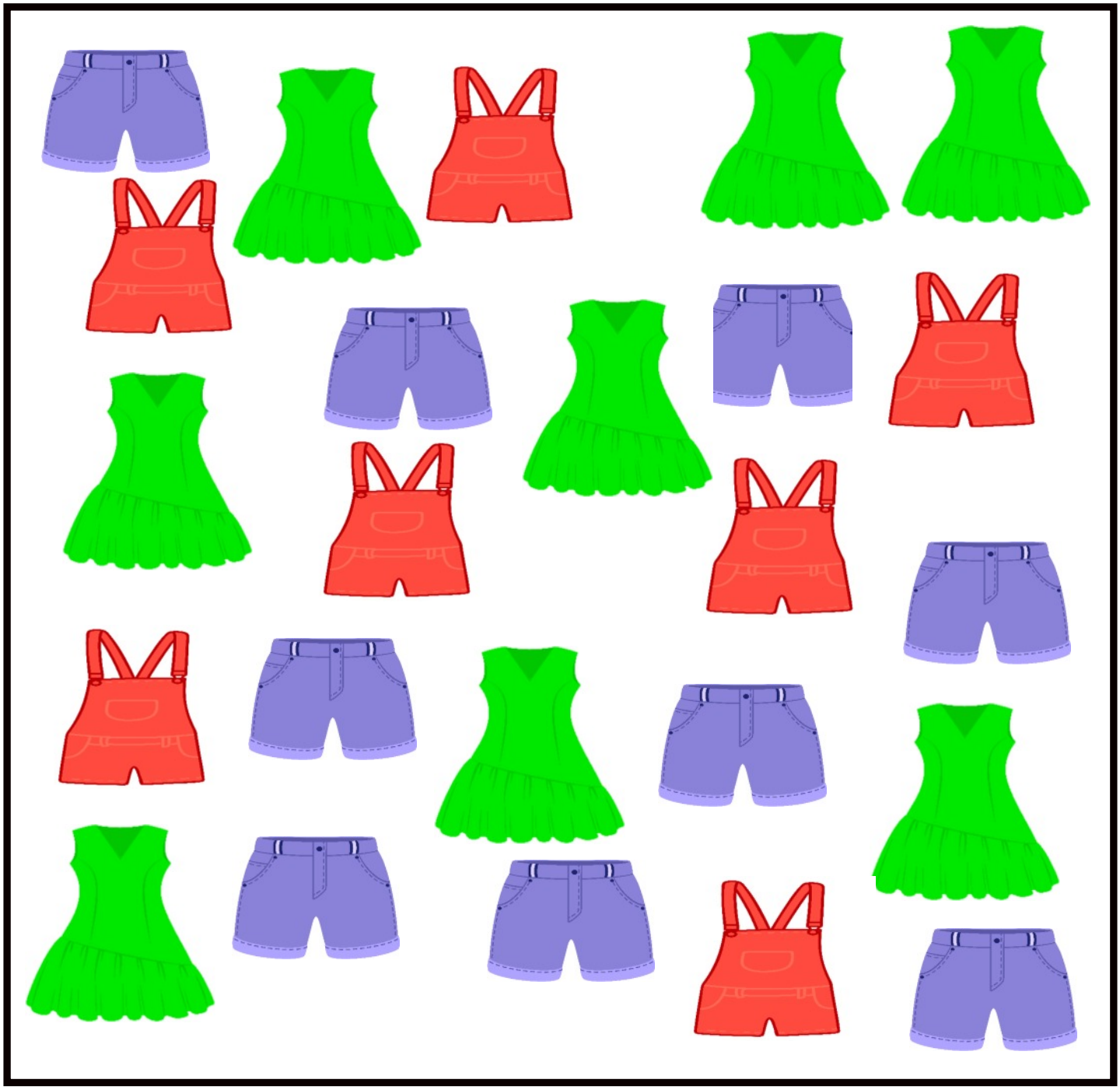

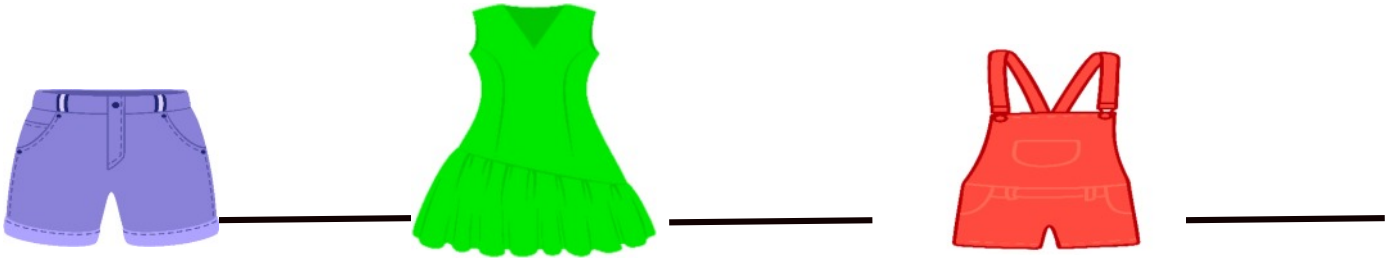

How many can you count?

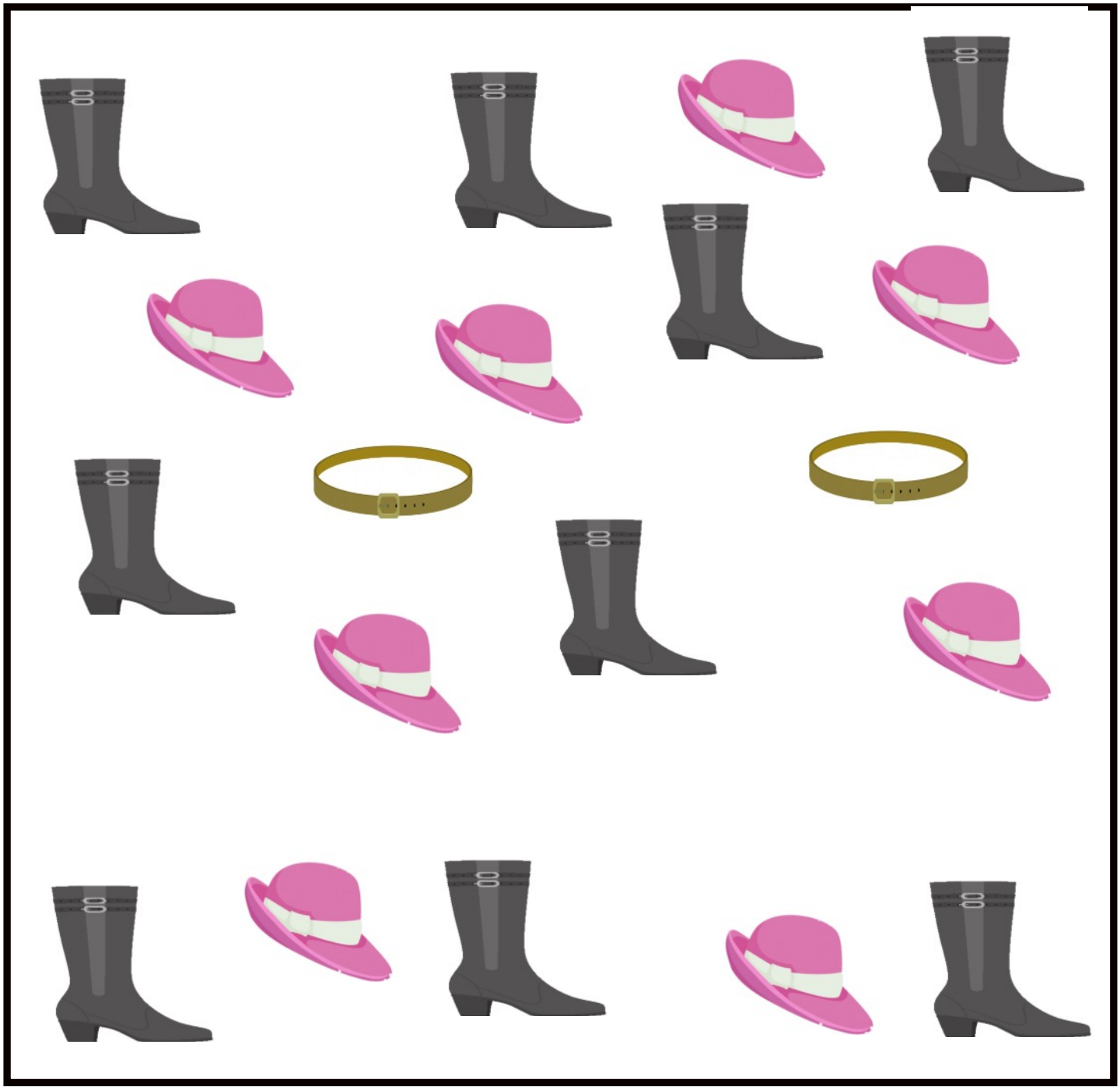

How many can you count?

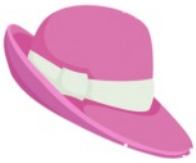 _____ 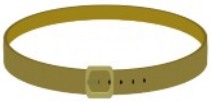 _____ 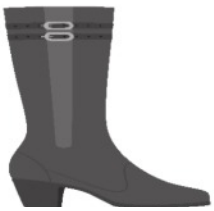 _____

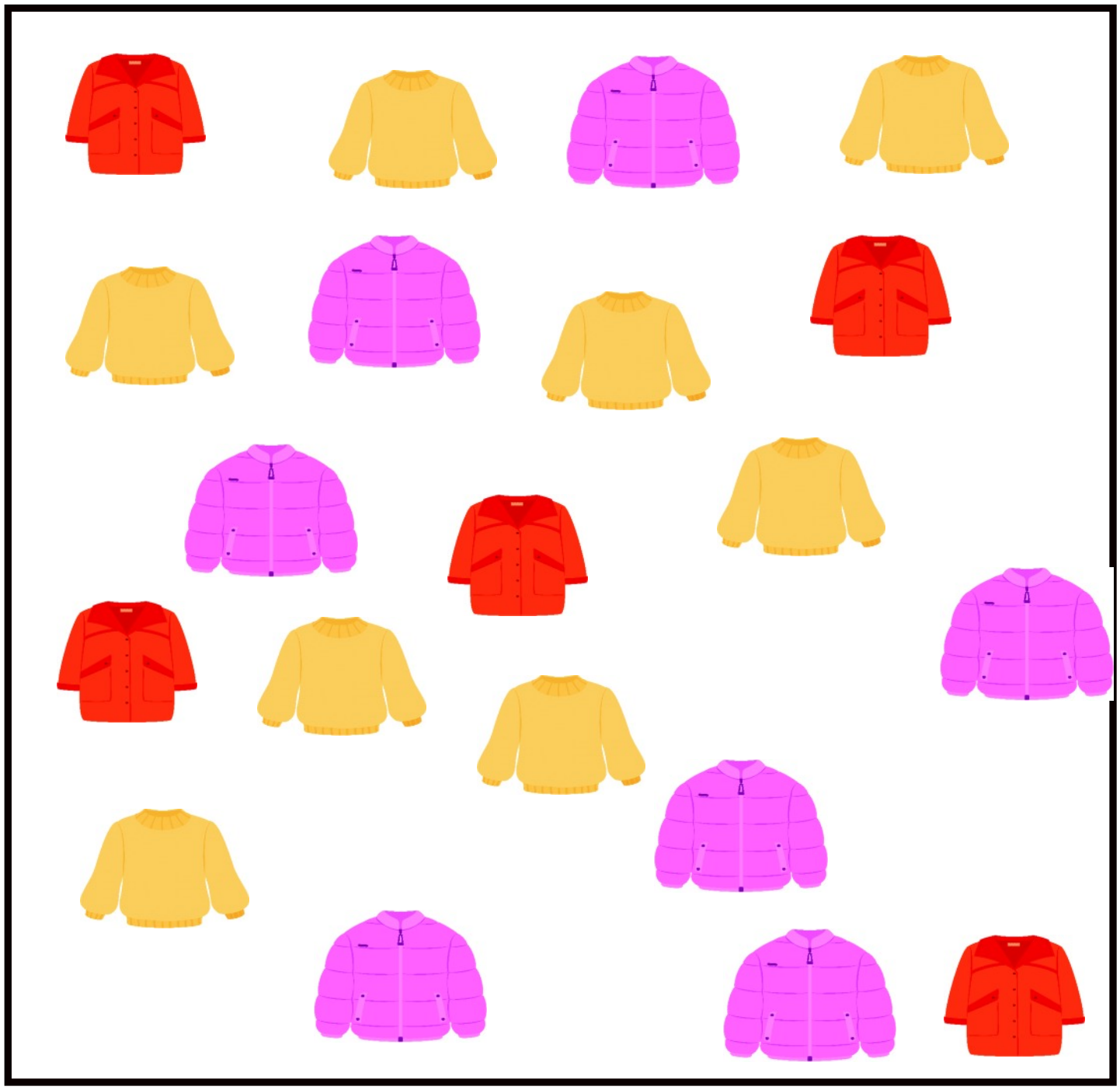

How many can you count?

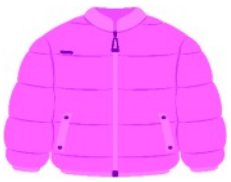 _____ 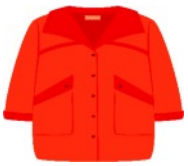 _____ 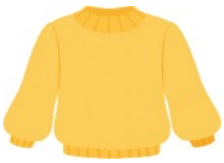 _____